
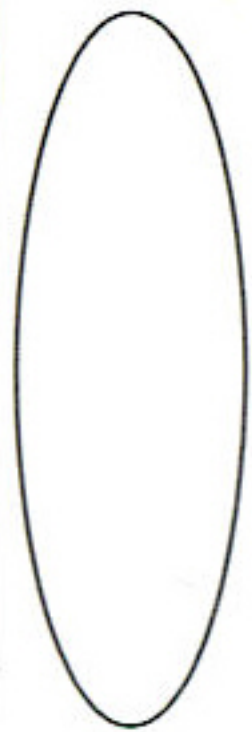



Map of the Indian Subcontinent

Directions: Tape these pages together to form a map of the Indian subcontinent. For each physiographic feature: 1) draw a symbol in the key below, 2) write the name of the feature, 3) write a brief description of the feature, and 4) indicate where the feature is located by drawing your symbol in the appropriate place on the map.





Symbol	Physiographic feature	Description